Maths Activities

Monday

Circle the set that has the **most** money		
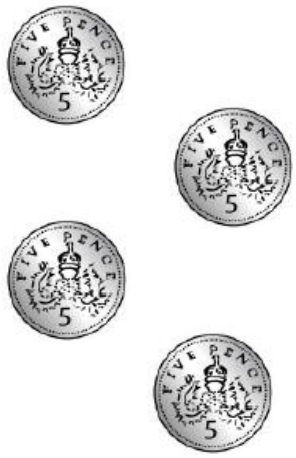	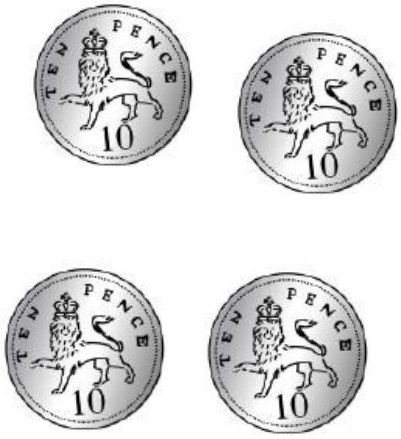	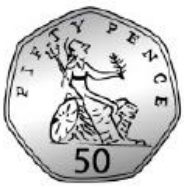

Circle the set that has the **least** money		
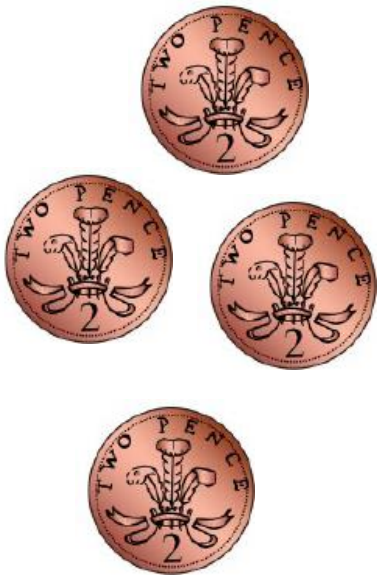	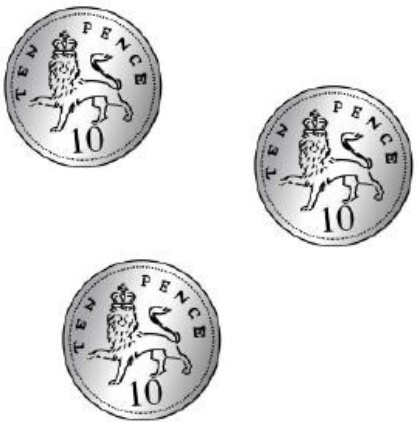	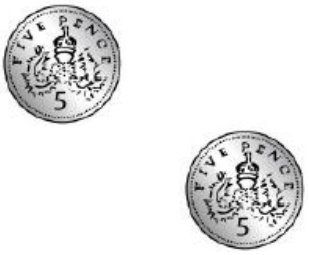

Maths Activities

Tuesday

	9p	9p	7p	12p
9p	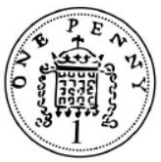	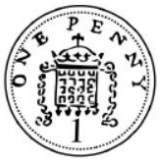		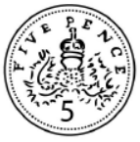
6p			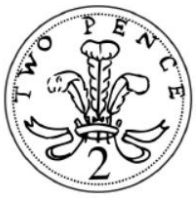	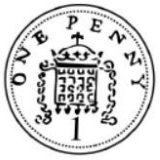
14p	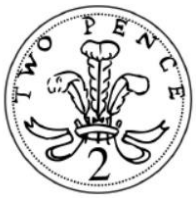	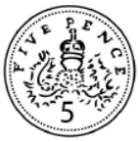		
8p		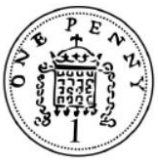		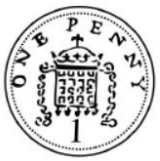

Maths Activities

Wednesday

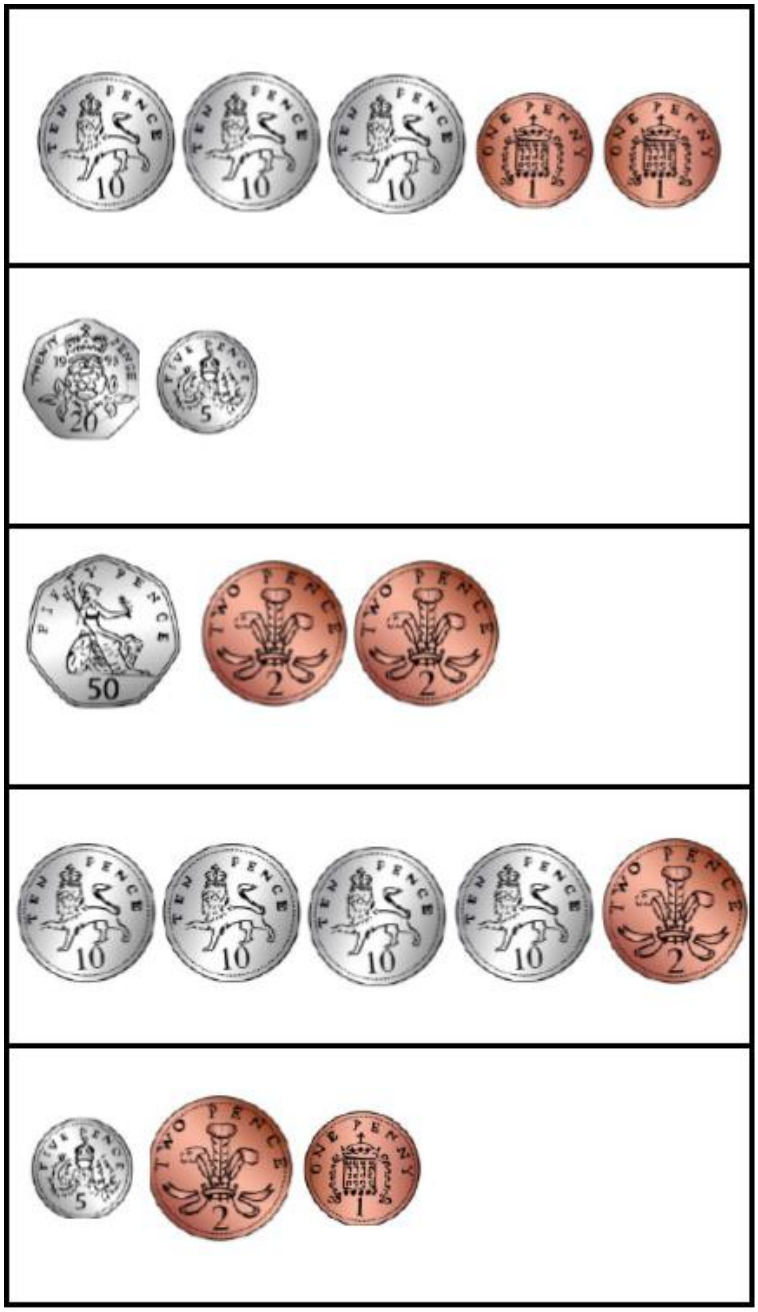

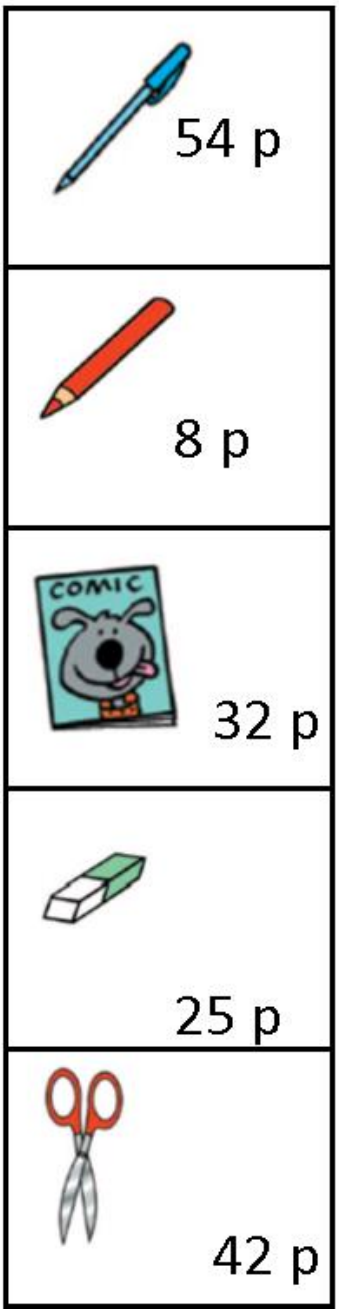

Maths Activities

Thursday

Fairyland

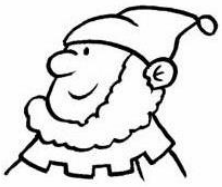

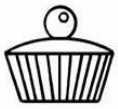

Cake..... 40 p

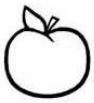

Apple..... 20 p

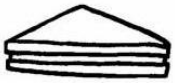

Sandwich..... 50 p

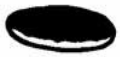

Chocolate biscuit..... 10 p

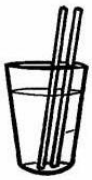

Orange juice..... 30 p

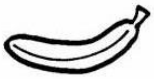

Banana..... 30 p

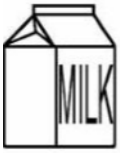

Milk..... 40 p

Maths Activities

Thursday

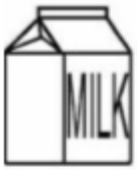

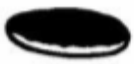

40 p + 10 p = 50 p

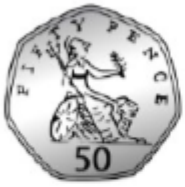

☐ + ☐ = ☐